Compare Lengths Measurement Worksheet for First Grade

Look at each picture and the ruler below it. Write how many units long the picture is in the box.

1. 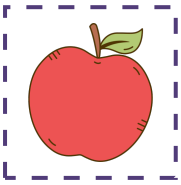

0 1 2 3 4

units

2. 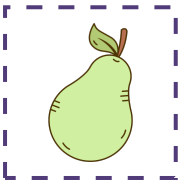

0 1 2 3

units

3. 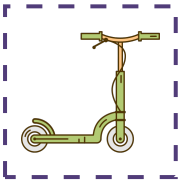

0 1 2 3 4 5 6 7 8

units

4. 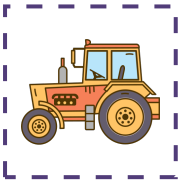

0 1 2 3 4 5 6

units

5. 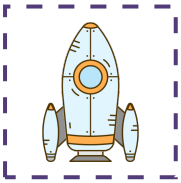

0 1 2 3 4 5

units