Compare Lengths on a Ruler Worksheet for 1st Grade

Look at each picture and the ruler below it. Write how many units long the picture is in the box.

1. 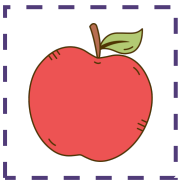

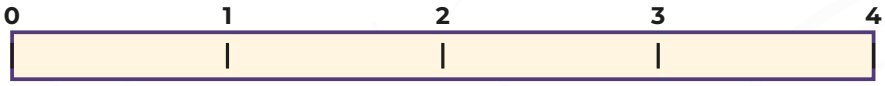

units

2. 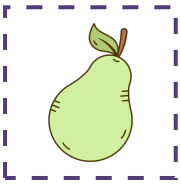

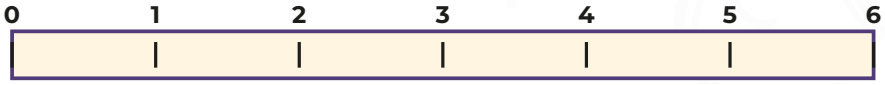

units

3. 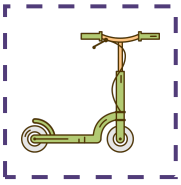

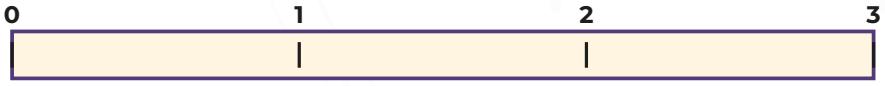

units

4. 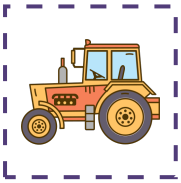

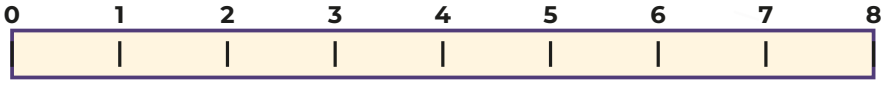

units

5. 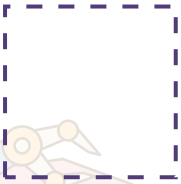

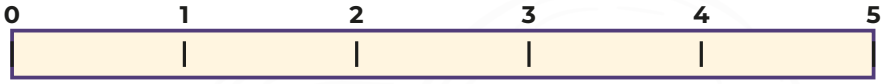

units